Use What You Know
Tell Time

Explore It

Show 4 o'clock.

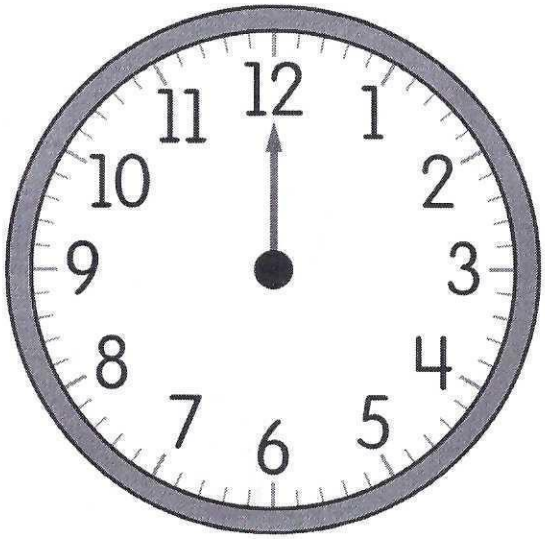

Show 7 o'clock.

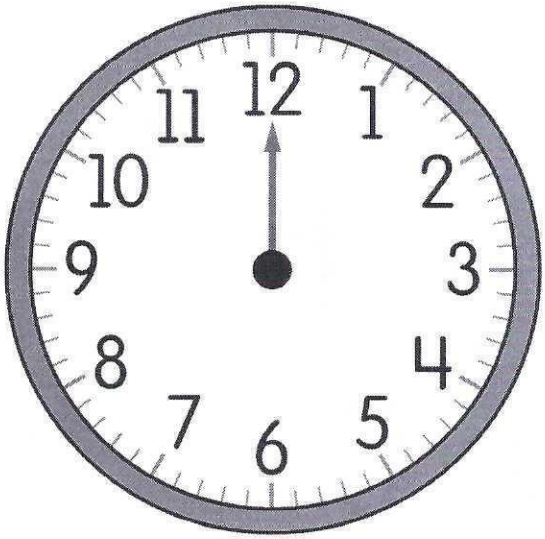

Show 10 o'clock.

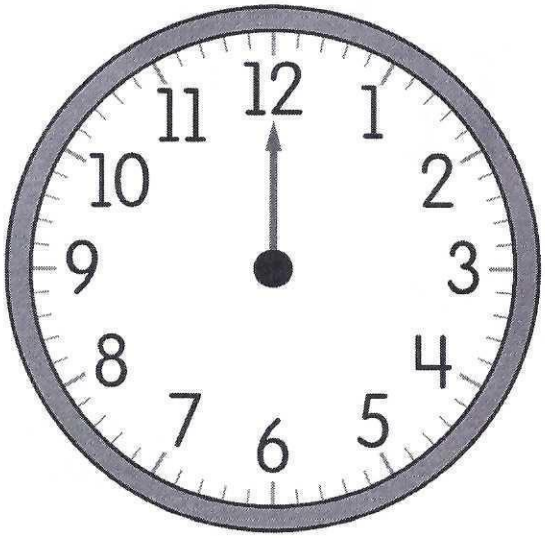

Show 2 o'clock.

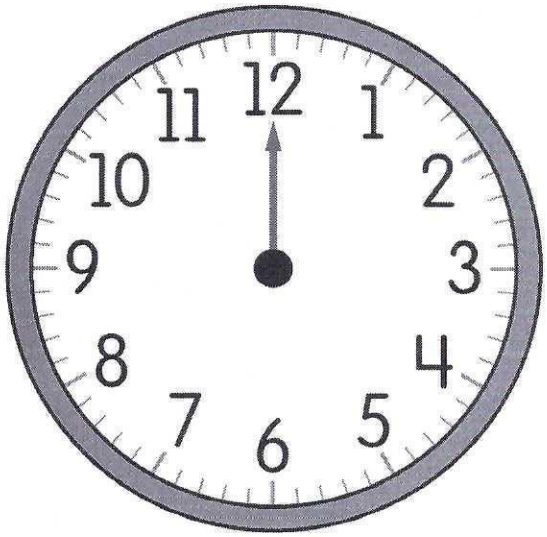

©Curriculum Associates, LLC Copying is not permitted.

Use What You Know
Tell Time

Try It

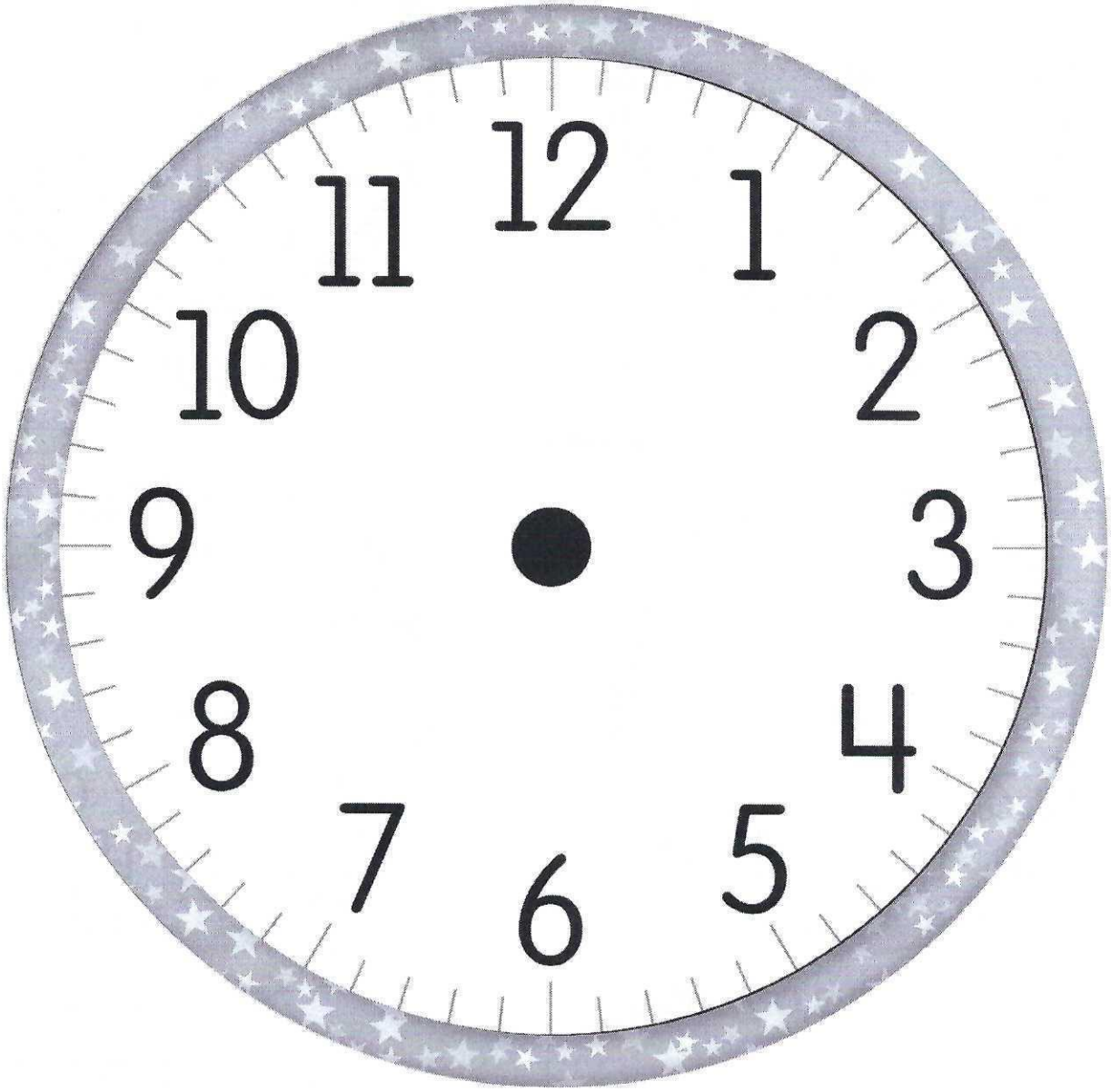

____ o'clock

©Curriculum Associates, LLC Copying is not permitted.

Explore Together
Tell Time

It is 2 o'clock.

Next, it is just past 2 o'clock.

Then it is almost 3 o'clock.

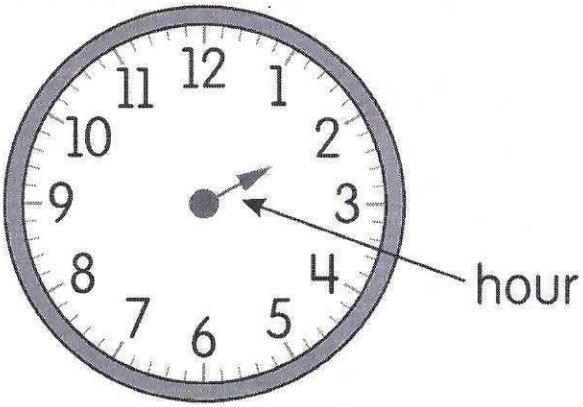

Where is the **hour hand** at each time?

Model It **Show the hour hand.**

Draw the **hour hand** to show the time.

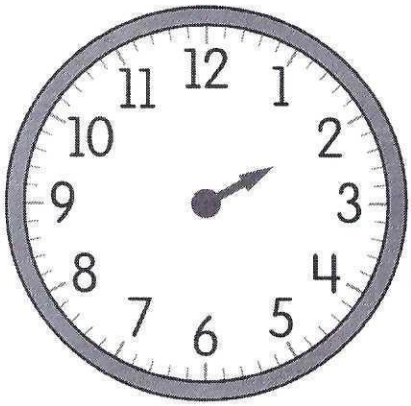

2 o'clock

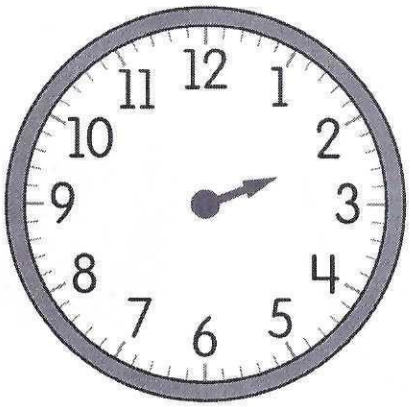

just past 2 o'clock

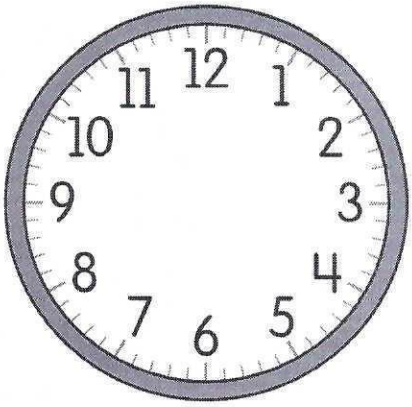

almost 3 o'clock

©Curriculum Associates, LLC Copying is not permitted.

Learn Together
Tell Time

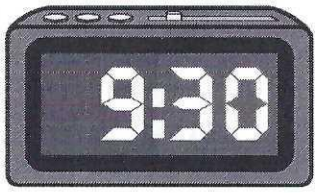

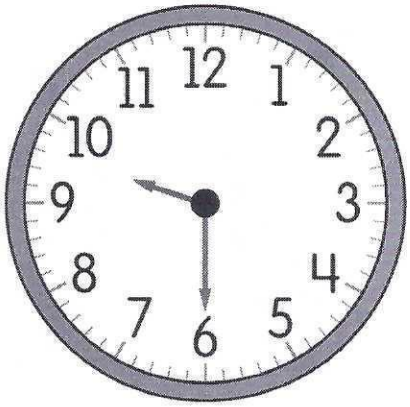

What time do these clocks show?

Model It **Read the time.**

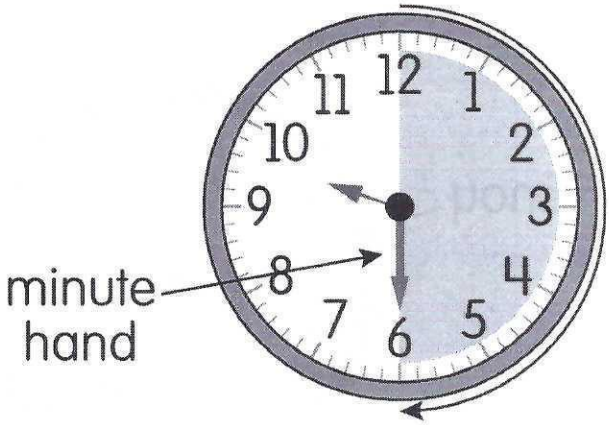

The **minute hand** is halfway around the clock.

The hour hand is halfway between 9 and 10.

It is half past _____.

It is 30 minutes after _____.

It is _____:30,

or nine thirty.

Talk About It **Do you agree? Why or why not?**

Buzz says 9:30 is halfway between 9:00 and 10:00.

So, 30 minutes is the same as a half hour.

©Curriculum Associates, LLC Copying is not permitted.

Practice Together

Tell Time

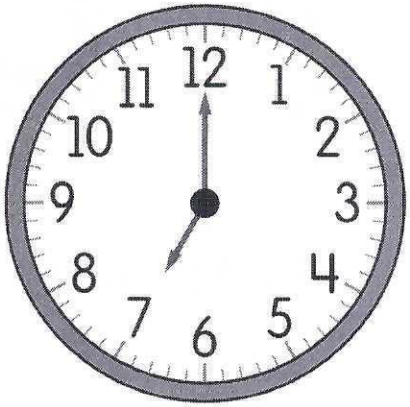

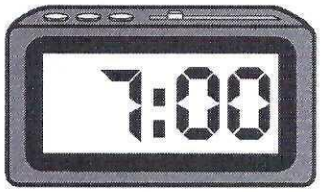

These clocks show the same time.

What time is it?

It is 7 **o'clock.**

1 Circle the clock that shows 4:00.

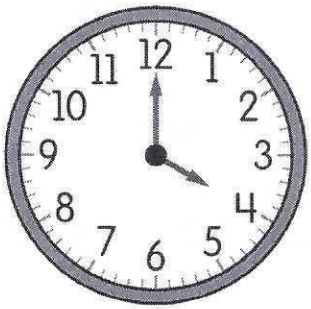

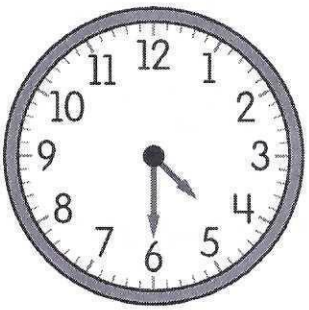

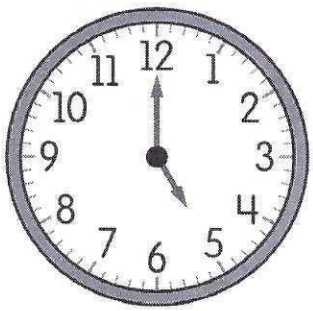

2

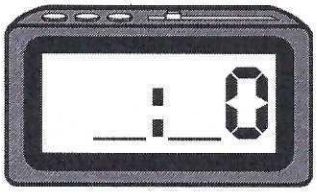

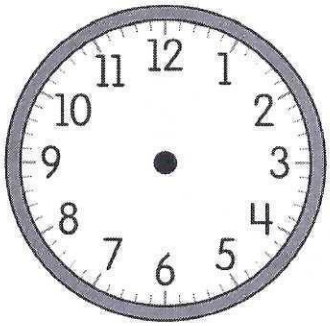

It is half past 3. Draw the time on these clocks.

©Curriculum Associates, LLC Copying is not permitted.

Practice by Myself

Tell Time

3

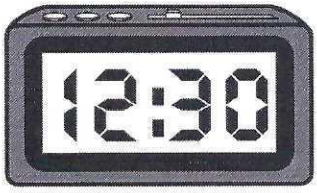

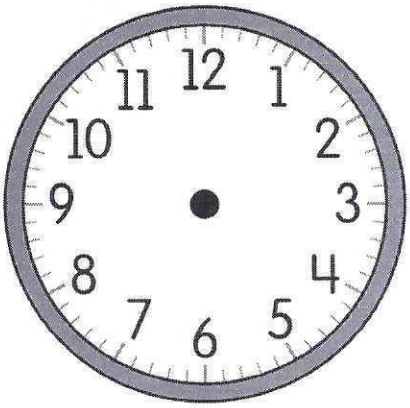

Read the digital clock. Draw the hands to show the time.

4 Circle the clock that shows 11:00.

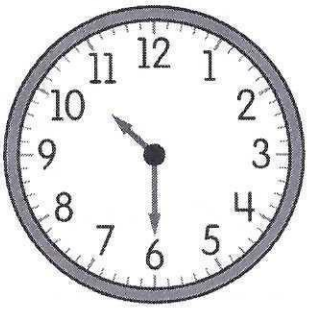

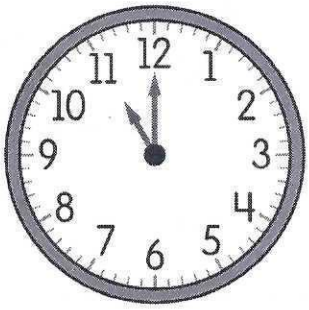

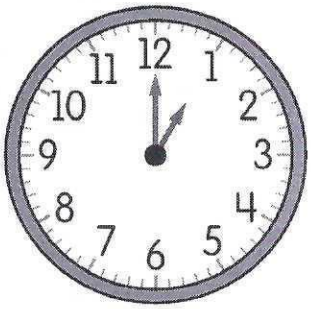

5

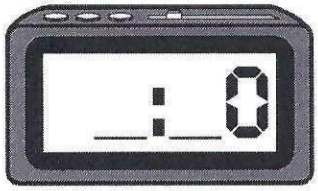

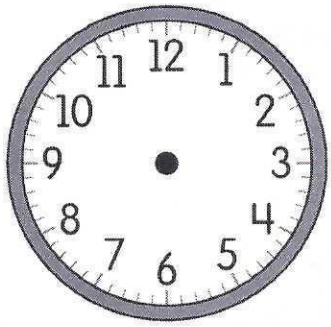

It is eight thirty. Draw the times on these clocks.

©Curriculum Associates, LLC Copying is not permitted.

Name _____

Look at the Example. Then solve.

Example

The hour hand on a clock shows the time.

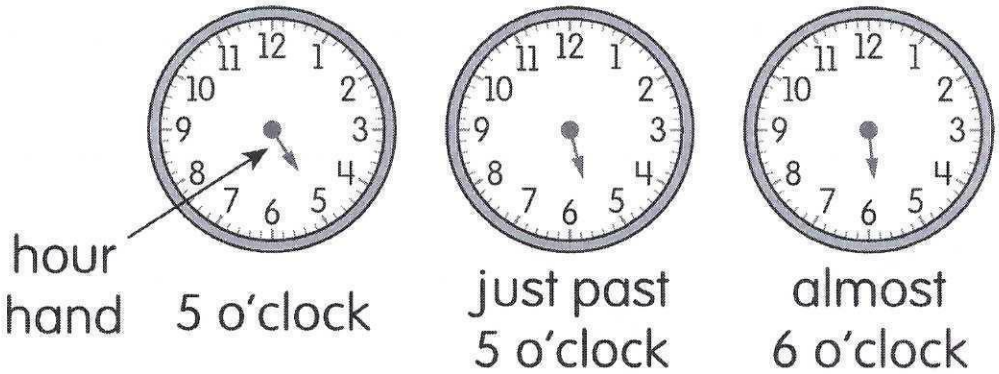

1 Which hour hand shows 1 o'clock? Circle the clock.

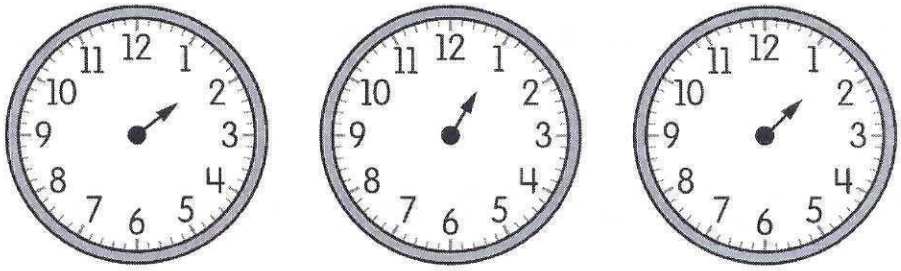

2 Which hour hand shows 8 o'clock? Circle the clock.

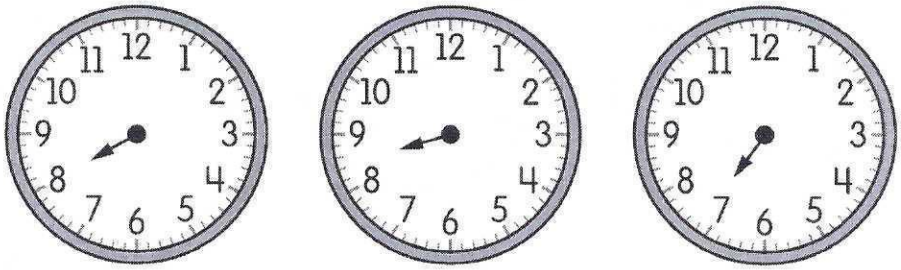

©Curriculum Associates, LLC Copying is not permitted.

3 Which hour hand shows almost 4 o'clock? Circle the clock.

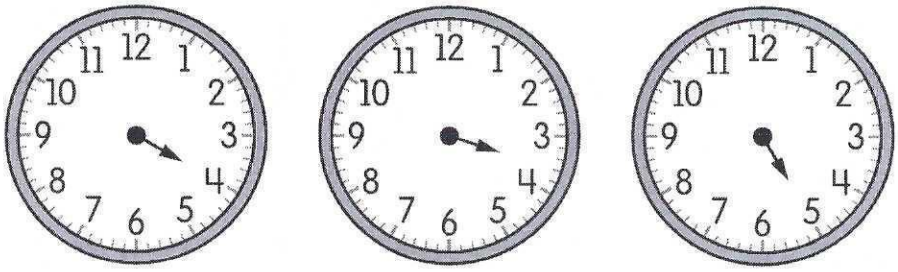

4 Draw a line from the time to the clock that shows that time.

11 o'clock just past 11 o'clock almost 12 o'clock

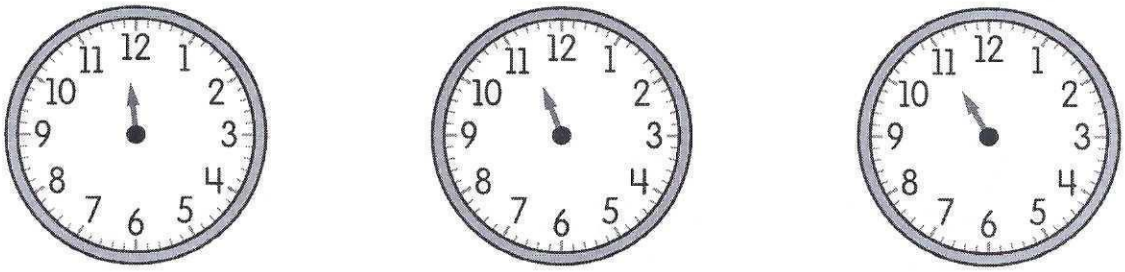

5 Draw the hour hand to show the times.

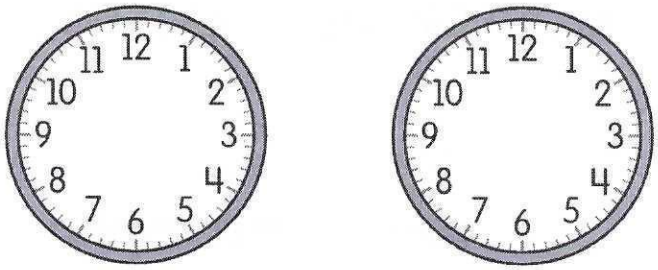

9 o'clock almost 10 o'clock

©Curriculum Associates, LLC Copying is not permitted.

Name _____

Look at the Example. Then solve.

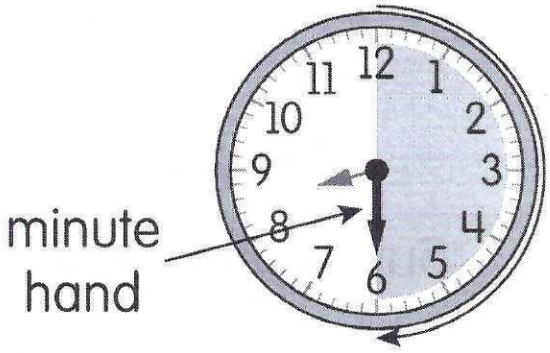

Example

The minute hand is halfway around the clock.
The hour hand is halfway between 8 and 9.
It is half past 8.
It is 30 minutes after 8.
It is 8:30, or eight thirty.

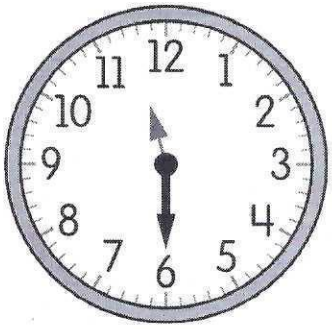

1 It is half past _____.

It is 30 minutes after _____.

It is _____:30.

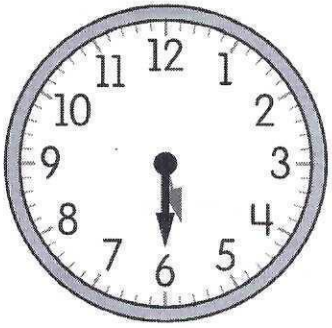

2 It is 30 minutes after _____.

It is half past _____.

It is _____:30.

©Curriculum Associates, LLC Copying is not permitted.

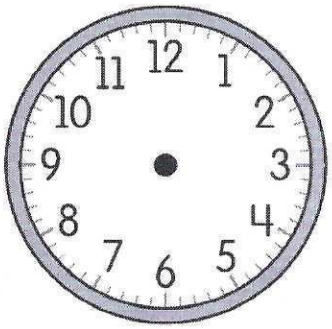

3 It is 12:30.

Draw hands on the clock to show the time.

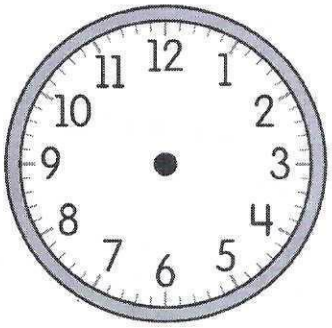

4 It is half past 2.

Draw hands on the clock to show the time.

---

5 How long did it take Jen to eat dinner?

Jen started eating.

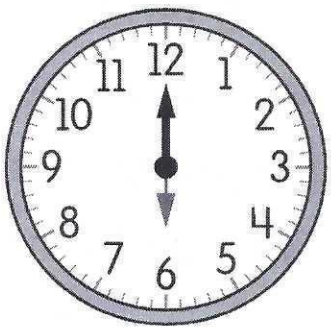

Jen finished eating.

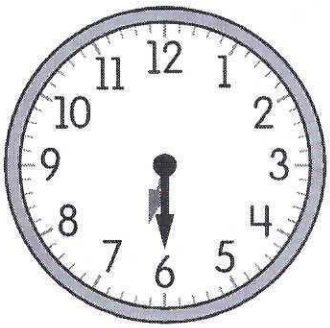

It took Jen _____ minutes to eat dinner.

©Curriculum Associates, LLC Copying is not permitted.

Name _____

Look at the Example. Then solve.

Example

Both clocks show 4:30.

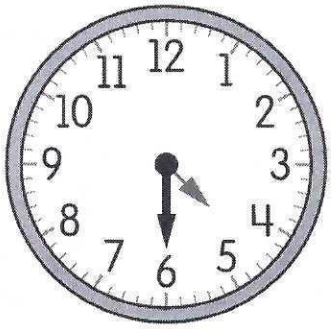

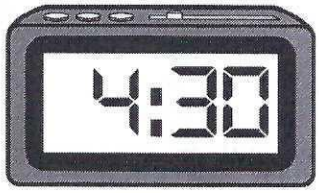

1 Circle the clock that shows 10:00.

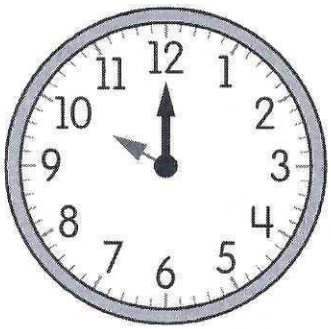

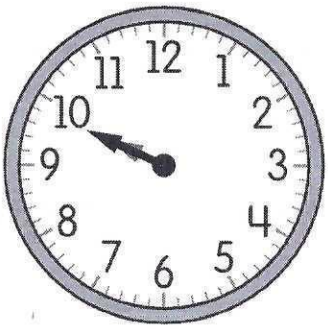

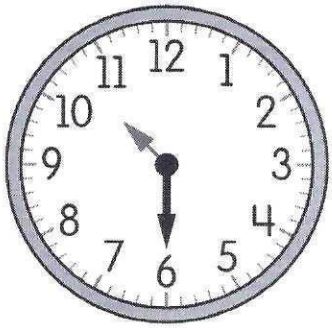

2 Circle the clock that shows 2:30.

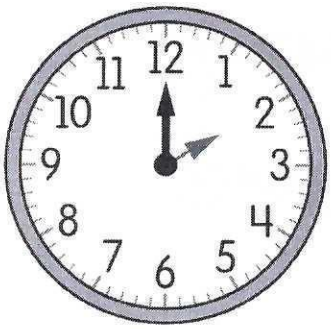

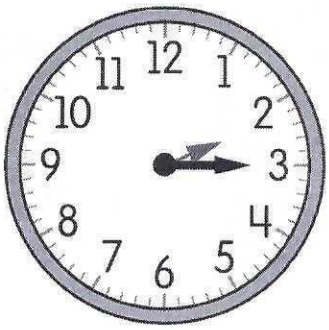

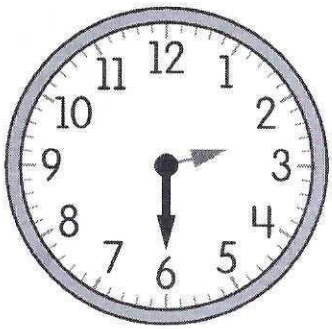

©Curriculum Associates, LLC Copying is not permitted.

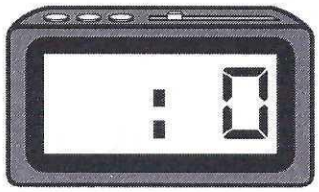

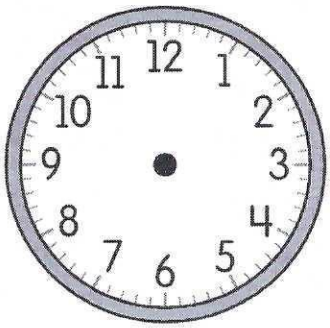

3 It is half past 7. Show the time on these clocks.

---

4 It is half past 1.

It is _____ minutes after _____ o'clock.

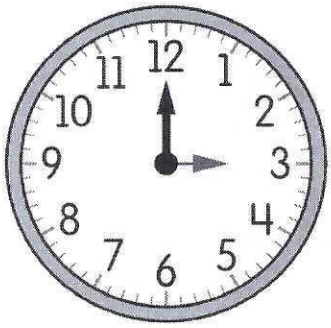

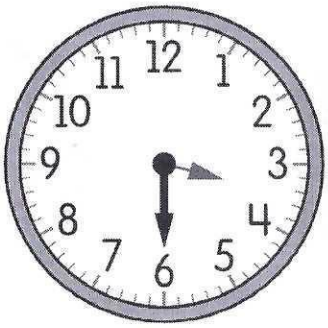

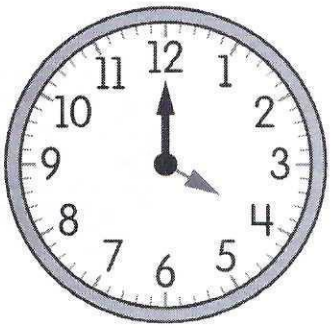

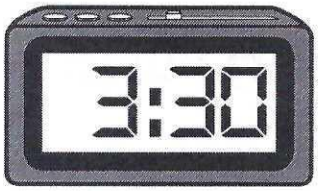

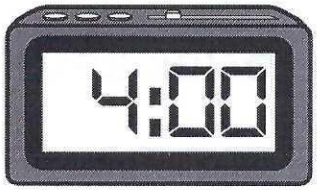

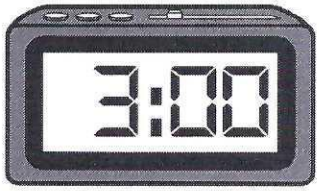

5 Draw lines to match the clocks that show the same times.

©Curriculum Associates, LLC Copying is not permitted.